Thursday 2nd April

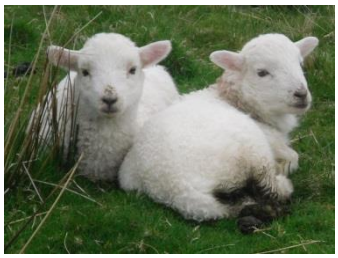

Good morning Year 4 ☺

Here is your timetable for today.

Reminder that the answers are provided but if you have any questions or require any feedback please message me directly on ddigby.airyhill@yeat.co.uk ! If you would like some feedback, please email a clear photo of your work or typed text for me to respond to.

PS – maybe you could start keeping a diary; one day these events we are living through will be history and interesting for people to learn about so keep up-to-date through Newsround and write down what you get up to and about the key events taking place in the world.

Mrs Digby x

Your work can be found at the bottom of this document… keep scrolling!

9am – 10am	**Maths**	**Maths arithmetic and new learning** in your books or word document.
10am – 10.30	**Break time**	**Break and relax time**
10:30 – 11.30	**English**	**Daily English activity and reading of a book** If you need a new book visit. https://www.oxfordowl.co.uk/for-home/find-a-book/library-page for a free e-book to enjoy
11:30 – 1pm	**Lunch time**	**Lunch time and relax time**
1pm – 1.30	**Spelling and times tables**	**Practise times tables / spellings / reading of a book**
1.30pm- 2pm	**P.E.**	**Break and relax time Daily Joe Wicks PE lesson** (this will support your physical and mental health – you know how important this is!) https://www.youtube.com/channel/UCAxW1XT0iEJo0TYlRfn6rYQ
2pm – 2.30	**Break time**	**Break and relax time**
2.30 – 3.30	**Wider learning activity**	

Maths

Warm up

1)

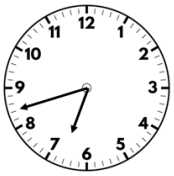

Find the sum of $\frac{2}{7}$ and $\frac{3}{7}$

2) What is the missing denominator?

$$\frac{3}{5} = \frac{12}{\_\_}$$

3)

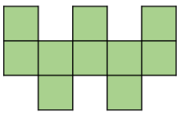

What is the area of the shape?

4) Add 392 and 1,509 together.

Main activity

Subtract from whole amounts.

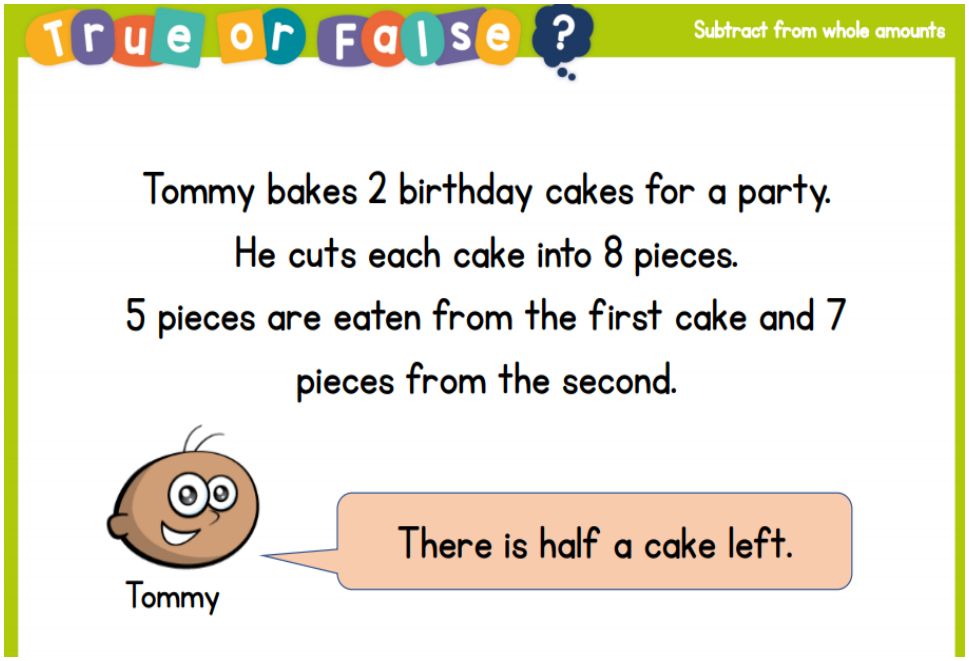

Here is an example of how to answer question 1

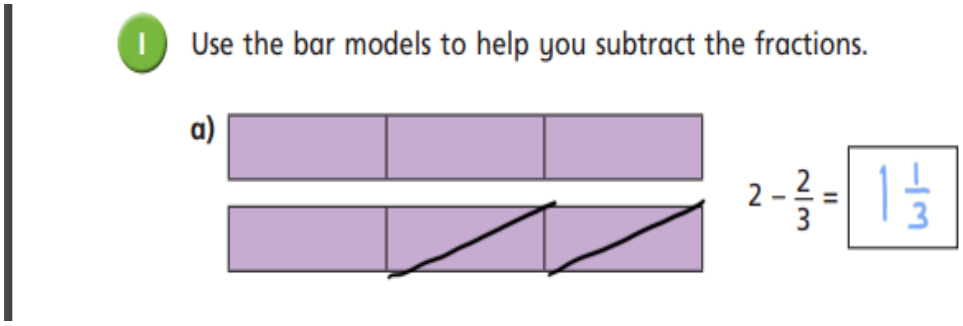

Subtract from whole amounts

Maths

1 Use the bar models to help you subtract the fractions.

a)

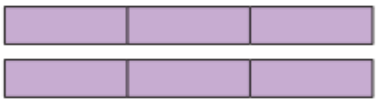

$2 - \frac{2}{3} = \square$

b)

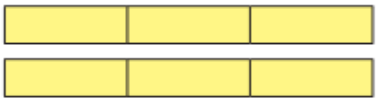

$2 - \frac{5}{3} = \square$

c)

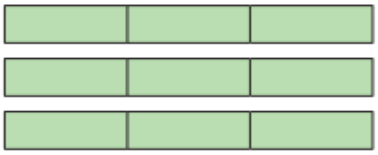

$3 - \frac{5}{3} = \square$

d)

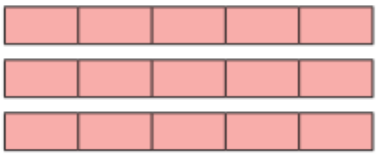

$3 - \frac{8}{5} = \square$

2 Complete the subtractions.

a) $\frac{8}{8} - \frac{5}{8} = \square$

b) $1 - \frac{5}{8} = \square$

c) $2 - \frac{5}{8} = \square$

d) $2 - \frac{5}{7} = \square$

e) $4 - \frac{5}{7} = \square$

f) $4 - \frac{7}{5} = \square$

3 Match the numbers with a difference of $\frac{3}{4}$

3	$2\frac{3}{4}$
1	$\frac{1}{4}$
2	$\frac{9}{4}$

4

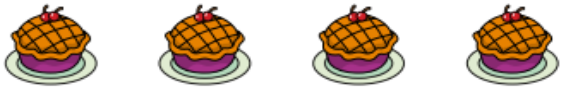

Aisha has 4 pies.

a) Aisha gives $\frac{5}{8}$ of a pie to Mo.

How many pies does Aisha have left?

Aisha has $\square$ whole pies and $\square$ of a pie left.

b) Aisha then gives 2 pies to Jack.

Calculate the difference between how much pie Aisha now has and how much pie Mo has.

$\square$

5

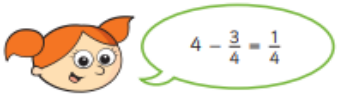

Alex is subtracting fractions.

Explain why Alex is incorrect.

6 Complete the calculations.

a) $3 - \square = 2\frac{3}{10}$

b) $4 - \square = 3\frac{3}{8}$

c) $\square - \frac{7}{12} = 3\frac{5}{12}$

d) $\square - \frac{5}{12} = 13\frac{7}{12}$

7

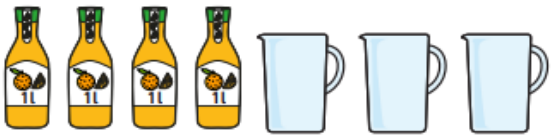

Teddy has 4 litres of juice and 3 jugs.

Teddy pours $\frac{3}{4}$ of a litre into each jug.

How much juice does Teddy have left?

Teddy has $\square$ litres of juice left.

Literacy

Easter

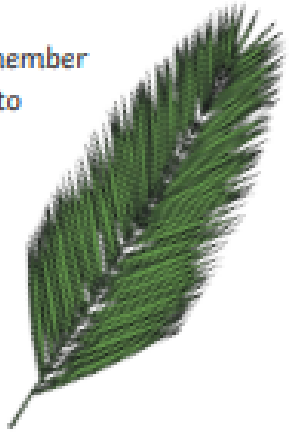

Easter is an important Christian festival, when Christians remember the death and **resurrection** of Jesus, who Christians believe to be the son of God.

Most Christians refer to the week before Easter as Holy Week. During this week, Christians remember the last week of Jesus' life. Holy Week contains many special days for Christians, beginning with Palm Sunday.

Palm Sunday

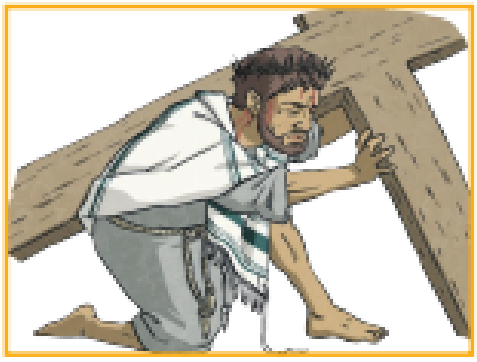

The Bible says that, on this day, Jesus and his **disciples** walked to Jerusalem for a Passover meal. Jesus sent two of his disciples to find a donkey. They brought the donkey to Jesus and draped cloaks on its back so that Jesus could ride on it. Lots of people had heard that Jesus was about to arrive so a large crowd had gathered to welcome him. As Jesus rode the donkey into Jerusalem, the crowd took palm leaves from the trees, laying them on the ground and waving them in the air in celebration.

Maundy Thursday

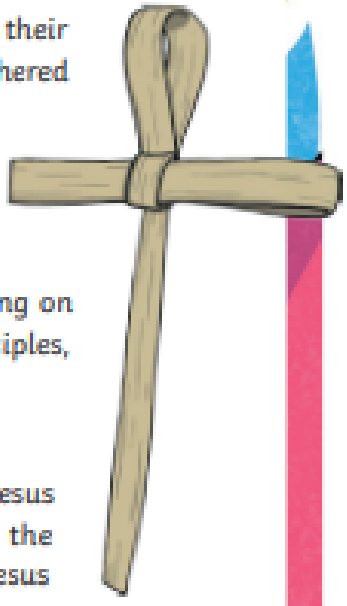

On this day, Jesus and his disciples gathered together to eat their last meal together, known as The Last Supper. As his friends gathered at the house, Jesus surprised them by washing their feet and told them that they should always love one another.

Jesus then passed bread and wine around the table. He explained that, after his death, his friends should share bread and wine to remember him by. It was later in the evening on Maundy Thursday when Jesus was betrayed by one his disciples, named Judas.

Good Friday

It was on Good Friday that Christians believe that Jesus died. Jesus was made to carry a heavy, wooden cross through the city to the place where he would be crucified. The Roman guards nailed Jesus

to the cross and placed a crown made of thorns on his head. Some Christians believe that, as Jesus suffered, the sky turned black.

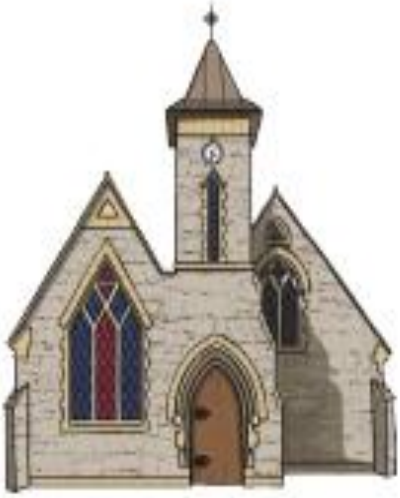

Holy Saturday

According to the Bible, the tomb of Jesus was found empty when his friends and family visited it. A heavy stone was rolled in front of the tomb's entrance and it was guarded by a Roman soldier.

Easter Sunday

Easter Sunday is a happy day for Christians because it is the day that they believe that Jesus was resurrected. According to the Bible, the tomb of Jesus was found empty when his friends and family visited it. That same day, and for 40 days afterwards, Jesus' disciples saw him and realised that God had raised him from the dead. The resurrection of Jesus is important to Christians because it gives the promise of eternal life in heaven.

To celebrate Jesus' resurrection, special church services are held on this day. Gifts, including Easter eggs, are given and the church is filled with flowers which symbolise new life.

Glossary

Disciples – Follower of Jesus during his lifetime.
Resurrection – Rising from the dead.

Questions

1. 'To celebrate Jesus' resurrection, special church services are held...' What does the word **resurrection** mean? Tick one.

   - ○ importance to others
   - ○ a long time ago
   - ○ returning to life
   - ○ being a special person

2. Match each question to the correct answer.

When did Jesus carry a heavy, wooden cross through the city?	Good Friday
On which day did The Last Supper occur?	Easter Sunday
On which day do Christians believe that Jesus rose from the dead?	Maundy Thursday

3. Name two things that Jesus did on Maundy Thursday.

   _____

   _____

4. What do some Christians believe happened to the sky while Jesus suffered?

   _____

5. Find and copy a word which tells you that the stone at the opening of Jesus' tomb weighed a lot.

   _____

6. Why is the resurrection of Jesus important to Christians?

   _____

Wider learning

Life skills

As part of Year 4's PHSE they are encouraged to learn new life skills☺

Today, I set you this challenge

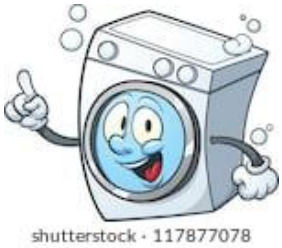

HOW TO USE A WASHING MACHINE

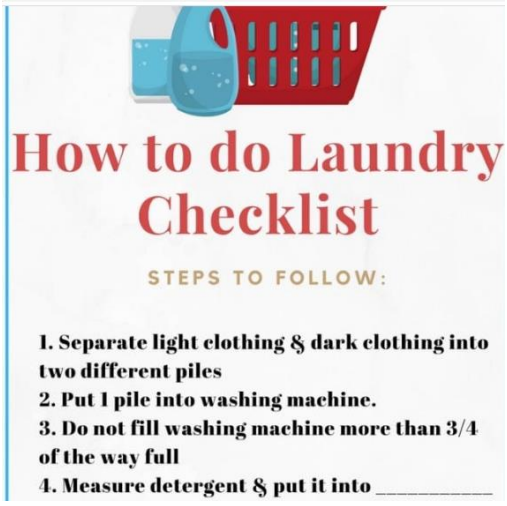

Here are some handy tips, but please work with a grown up before attempting to do this!!

Maybe you could send me photos of you using the washing machine or write out your own set of instructions.

Answers

Maths

1. 5/7 2. 12/20 3. 10 squares 4. 1,901

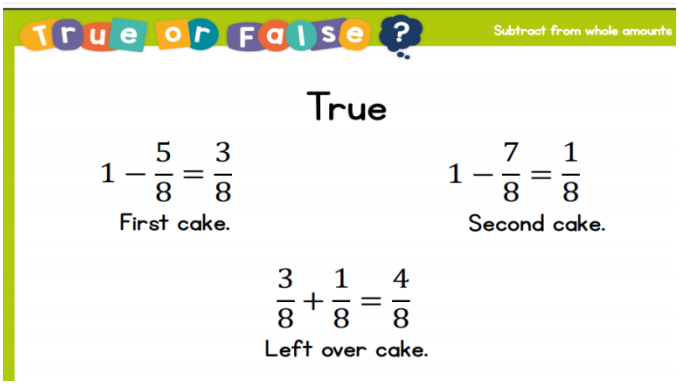

True or false?

Subtract from whole amounts

Maths

1 Use the bar models to help you subtract the fractions.

a) 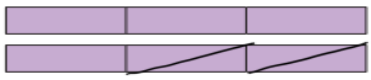

$2 - \frac{2}{3} = \boxed{1\frac{1}{3}}$

b) 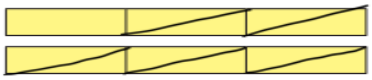

$2 - \frac{5}{3} = \boxed{\frac{1}{3}}$

c) 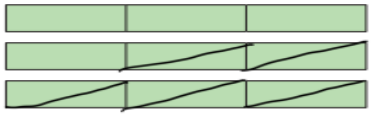

$3 - \frac{5}{3} = \boxed{1\frac{1}{3}}$

d) 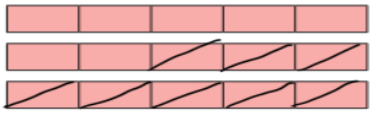

$3 - \frac{8}{5} = \boxed{1\frac{2}{5}}$

2 Complete the subtractions.

a) $\frac{8}{8} - \frac{5}{8} = \boxed{\frac{3}{8}}$

b) $1 - \frac{5}{8} = \boxed{\frac{3}{8}}$

c) $2 - \frac{5}{8} = \boxed{1\frac{3}{8}}$

d) $2 - \frac{5}{7} = \boxed{1\frac{2}{7}}$

e) $4 - \frac{5}{7} = \boxed{3\frac{2}{7}}$

f) $4 - \frac{7}{5} = \boxed{2\frac{3}{5}}$

3 Match the numbers with a difference of $\frac{3}{4}$

3	$2\frac{3}{4}$
1	$\frac{1}{4}$
2	$\frac{9}{4}$

4

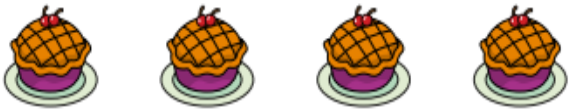

Aisha has 4 pies.

a) Aisha gives $\frac{5}{8}$ of a pie to Mo.

How many pies does Aisha have left?

Aisha has $\boxed{3}$ whole pies and $\boxed{\frac{3}{8}}$ of a pie left.

b) Aisha then gives 2 pies to Jack.

Calculate the difference between how much pie Aisha now has and how much pie Mo has.

$\boxed{\frac{3}{4}}$ of a pie

5

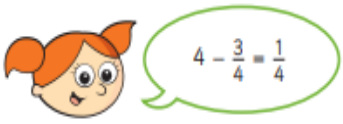

Alex is subtracting fractions.

Explain why Alex is incorrect.

6 Complete the calculations.

a) $3 - \boxed{\frac{7}{10}} = 2\frac{3}{10}$

b) $4 - \boxed{\frac{5}{8}} = 3\frac{3}{8}$

c) $\boxed{4} - \frac{7}{12} = 3\frac{5}{12}$

d) $\boxed{14} - \frac{5}{12} = 13\frac{7}{12}$

7

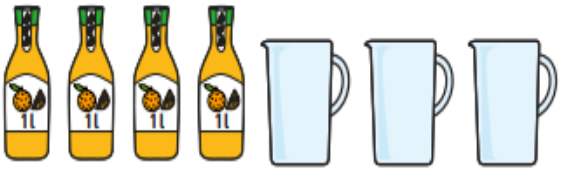

Teddy has 4 litres of juice and 3 jugs.

Teddy pours $\frac{3}{4}$ of a litre into each jug.

How much juice does Teddy have left?

Teddy has $\boxed{1\frac{3}{4}}$ litres of juice left.

© White Rose Maths Ltd

Answers

1. 'To celebrate Jesus' resurrection, special church services are held...' What does the word resurrection mean? Tick one.

   - ○ importance to others
   - ○ a long time ago
   - ⊘ **returning to life**
   - ○ being a special person

2.

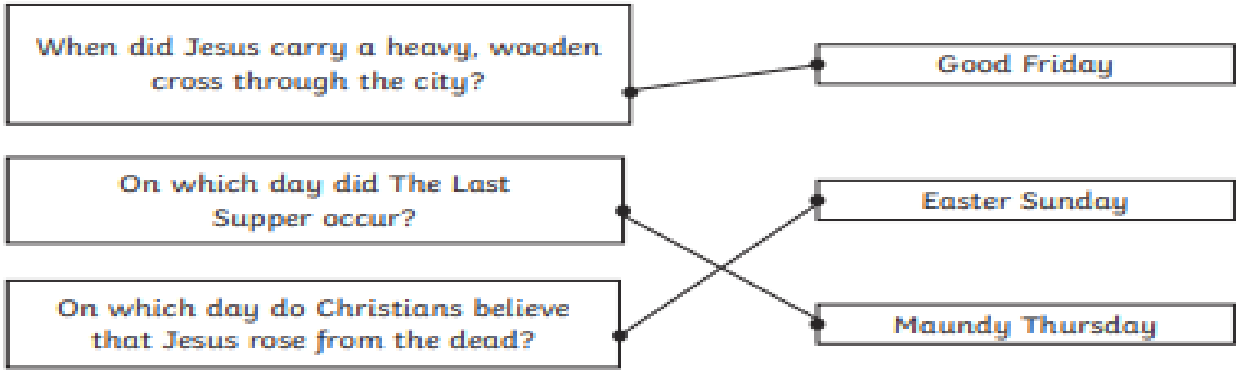

Match each question to the correct answer.

3. Name two things that Jesus did on Maundy Thursday.

   Accept any two of the following: Jesus gathered at a house with his disciples; He ate a meal with the disciples; He washed his friends' feet; He told his friends that they should love one another; He passed bread and wine around the table; He explained that his friends should share bread and wine to remember him by.

4. What do some Christians believe happened to the sky while Jesus suffered?

   Some Christians believed that the sky turned black while Jesus suffered.

5. Find and copy a word which tells you that the stone at the opening of Jesus' tomb weighed a lot.

   heavy

6. Why is the resurrection of Jesus important to Christians?

   Jesus' resurrection gives the promise of eternal life in heaven to Christians.

See you tomorrow, last day before the Easter holidays☺