Thursday 2nd April 2020

Good morning Year 2 ☺

Here is your timetable for the day. Answers will be provided at the bottom but if you do have any questions or feedback just email me a clear photo of your work. As always, remain hard working like I know you are and please keep yourselves safe. I cannot wait to see you all again soon.

PS – if you want to, why don't you start keeping a diary? One day in the future, the events we are living though now will become history and will be very interesting for people to learn about. You could be the next Samuel Peyps! ;)

Speak soon, Miss Thorpe x

Keep scrolling….your work is at the bottom!

9:00 – 10 am	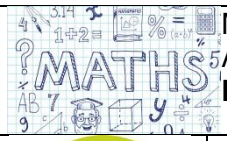	Maths task Answers in your yellow exercise books **Email me if you're stuck on lthorpe.airyhill@yeat.co.uk**
10:00 – 10:30 am	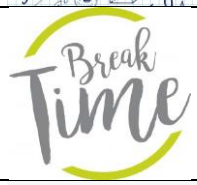	Break and relax time
10:30 – 11:30 am	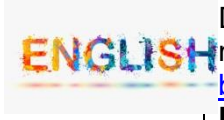	Daily English activity + reading of a book – if you need a new book visit https://www.oxfordowl.co.uk/for-home/find-a-book/library-page/ for a free e-book to enjoy **Email me if you're stuck on lthorpe.airyhill@yeat.co.uk**
11:30 – 1:00pm	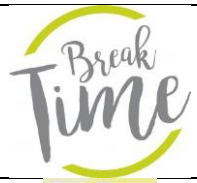	Lunch time and relax time
1:00 – 1:30 pm	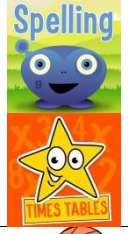	Practise times tables / spellings / reading of a book
1:30 – 2:00pm	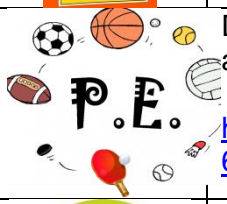	Daily Joe Wicks PE lesson (this will support your physical and mental health – **super important!**) https://www.youtube.com/channel/UCAxW1XT0iEJo0TYlRfn6rYQ
2:00- 2:30pm	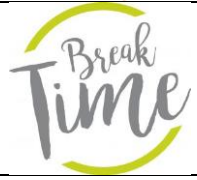	Break and relax time

2:30 – 3:30pm	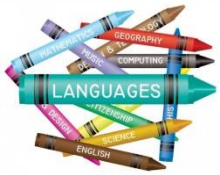	Wider learning activity (choose from an activity set by the class teacher each day or an activity planned by a parent / carer. This might be topic based or something to do around your house)

Maths learning for today…

STARTER!

1)

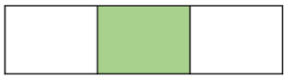

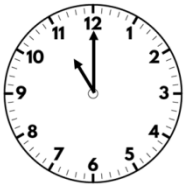

Does the picture show $\frac{1}{3}$ shaded?

2) Work out one half of 24

3)

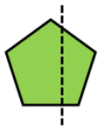

Is the line of symmetry correct?

4) Work out 27 + 9

1

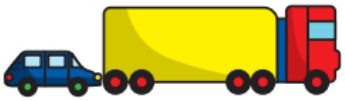

Eva has a toy car and a toy truck.
The toy car is 12 cm long.
The toy truck is 7 cm longer than the toy car.

a) How long is the toy truck?

cm

b) What is the total length of both toys together?

cm

3

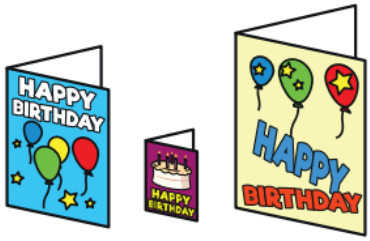

Jack, Teddy and Aisha buy cards for Dora's birthday.

- Teddy's card is 12 cm high.
- Jack's card is half the height of Teddy's card.
- Aisha's card is 3 cm taller than Teddy's card.

a) What is the height of Jack's card?

cm

b) What is the height of Aisha's card?

cm

c) What is the difference in height between Jack's card and Aisha's card?

cm

English learning for today…

Sea Spray Swimming Pool
FREE swimming lessons for YOU

Are you aged between 5 and 10? Would you like to learn to swim or to improve your swimming skills? Then you may be interested in our fantastic offer during the school summer holidays.

Sea Spray Swimming Pool is running a super ten-day swimming course and we are making you an offer you can't refuse because two of the lessons will be completely free!

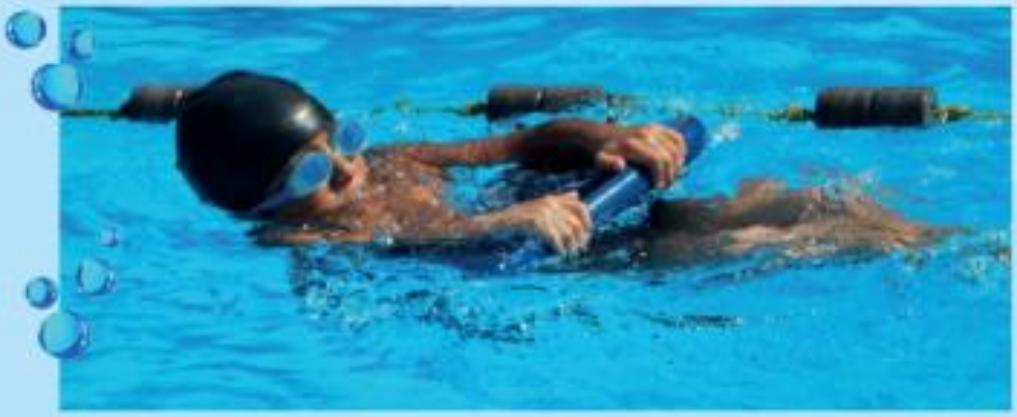

The lessons are suitable for complete beginners to advanced swimmers. The instructors are trained to teach swimming, life-saving and all water skills. Are you scared of water? Don't worry! Our trainers are experts in dealing with nervous beginners.

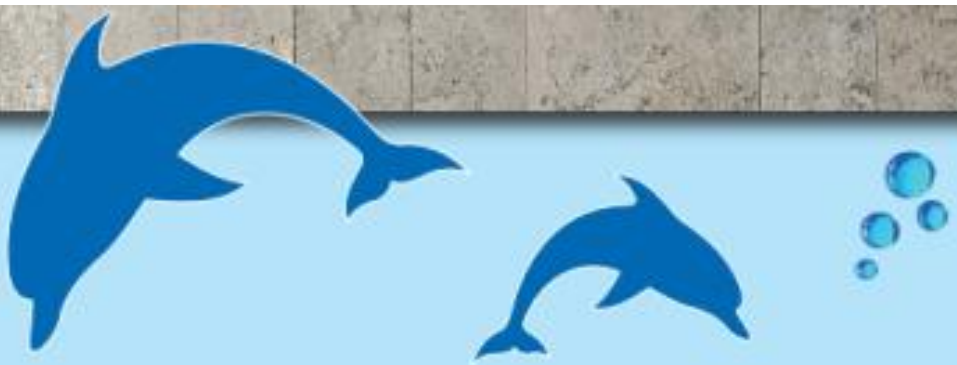

The lessons will run from 1st – 14th August.

To join, all you have to do is come to Sea Spray Pool for your first lesson on Monday, 1st August at 10:00am and bring:

- a swimming kit
- a towel
- a packed lunch.

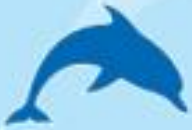

You must bring an adult with you, so speak to your parents or carers about this wonderful offer. Your swimming ability will be checked and you will be put into one of three groups:

- **Tadpole**
- **Goldfish**
- **Dolphin.**

During your lessons, we ask you to keep to these 'golden' rules:

1. Listen to the trainers and follow their instructions at all times.
2. Help to keep changing rooms clean and tidy.
3. Do not shout or dive into the pool.

Sea Spray Pool will provide all of your equipment and the swimming instructors.

At the end of the course, there will be a gala with races and a party.

(page 5)

4 **Find** and **copy two** things children have to take when they go to the lessons.

1. _____

2. _____

(page 5)

5 *'golden' rules*

This means the rules are...

Tick **one**.

very expensive to follow.	☐	only for good swimmers.	☐
very important.	☐	completely useless.	☐

(pages 4-5)

6 Put ticks in the table to show which sentences are **true** and which are **false**.

Sentence	**True**	**False**
The lessons are only for good swimmers.		
A six-year-old could take part in the lessons.		
Children can sign up on their own.		
There is a party at the end of the course.		

<u>Optional - wider learning for today…</u>

Today it's SCIENCE!

The results from the broad bean science experiment we set up in class are in.

Miss Thorpe brought home our broad bean seeds and continued to give them what they needed to see how they would grow. Let's take a look at how they've grown under the different conditions.

BB Sun and water As you can see, this broad bean has begun germination. It has completely broken out of its seed coat and you can see the new plant growing from the seed. It has become a seedling.	**BB Sun no water** Nothing happened at all to this poor seed
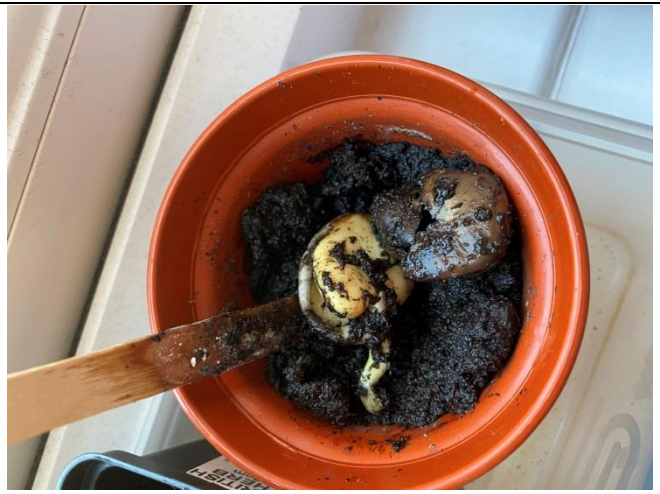	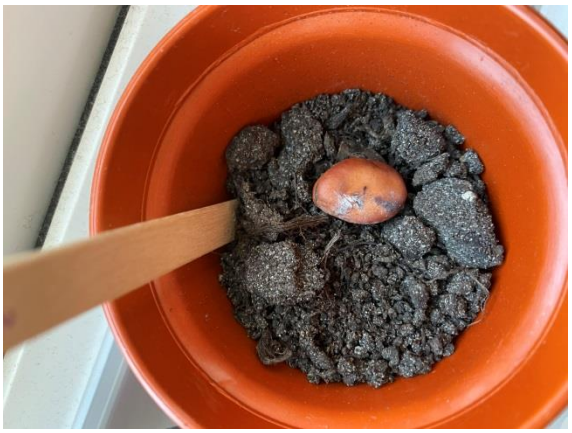

BB Water no sun This broad bean had a tiny crack in the seed coat but nothing else	**BB no sun no water** Nothing happened at all to this poor seed
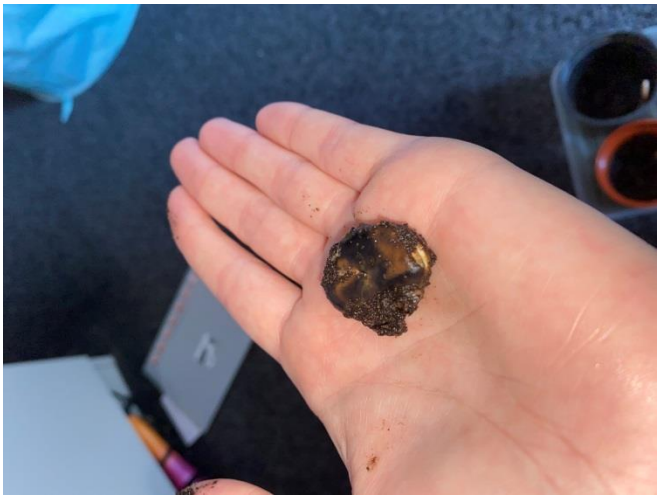	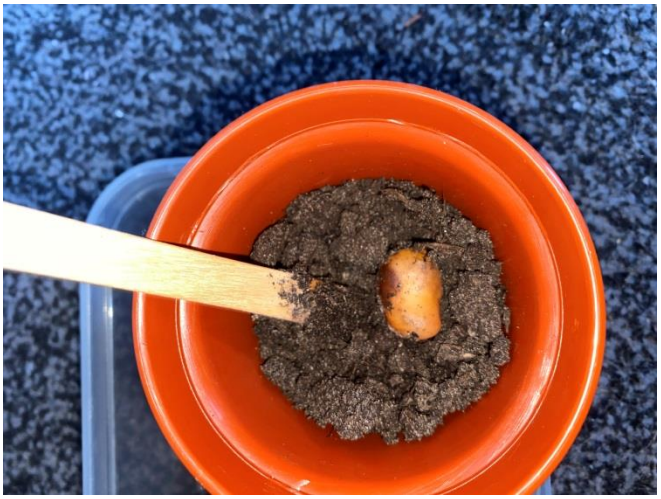

Write up/draw a picture explaining what our results show.

You should consider think about:

Which conditions helped our seeds grow the best?
Why is this?

Which conditions were the worst for our seed?
Why is this?

Did you think this was going to happen?

How could you use what you have learnt in the future?

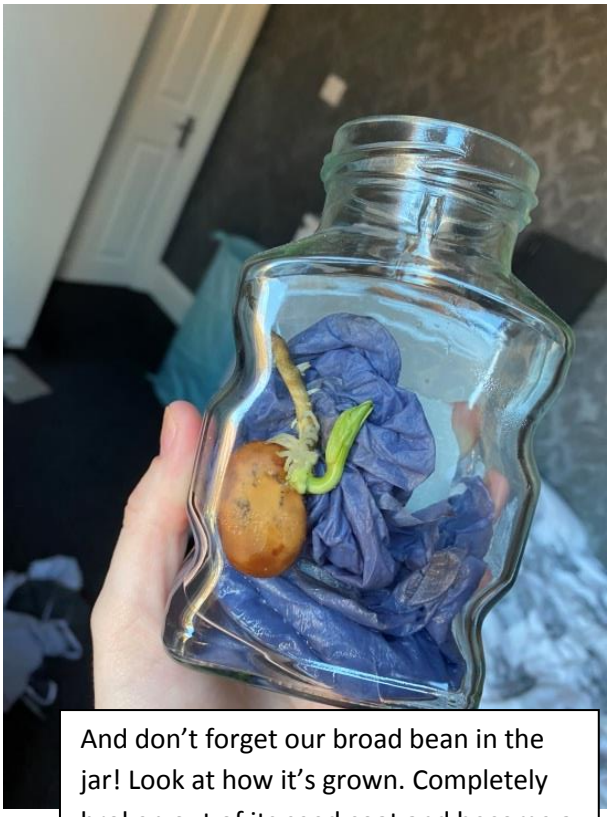

And don't forget our broad bean in the jar! Look at how it's grown. Completely broken out of its seed coat and become a seedling working its way towards becoming a flowering plant ☺

Now check your answers…

Maths

Starter:

Yes
12
No
36
11 o'clock

Activity:

The toy truck is 19cm
31cm
Jacks card is 6cm
Aisha's card is 15cm
6cm jump to 15cm OR 15cm – 6cm = **9cm**

English

4. swimming kit
Packed lunch
Towel
Adult helper/carer

5. very important

6.

Sentence	True	False
The lessons are only for good swimmers.		✓
A six-year-old could take part in the lessons.	✓	
Children can sign up on their own.		✓
There is a party at the end of the course.	✓	

Wider learning

Email me photos for feedback ☺ lthorpe.airyhill@yeat.co.uk